Multiply a non-unit fraction by an integer

White Rose MATHS

1 Complete the calculations.

Use the bar models to help you.

a)

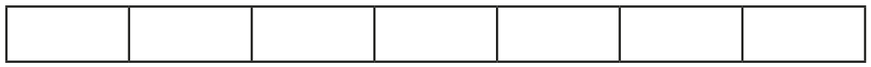

$\frac{2}{7} + \frac{2}{7} = \square$ $\qquad$ $2 \times \frac{2}{7} = \square$

b)

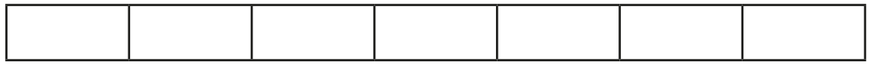

$\frac{2}{7} + \frac{2}{7} + \frac{2}{7} = \square$ $\qquad$ $3 \times \frac{2}{7} = \square$

c)

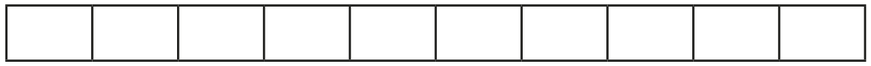

$\frac{3}{10} + \frac{3}{10} + \frac{3}{10} = \square$ $\qquad$ $3 \times \frac{3}{10} = \square$

d)

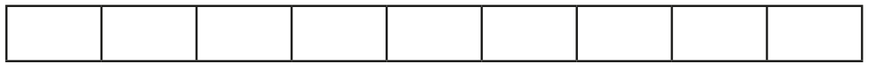

$\frac{2}{9} + \frac{2}{9} + \frac{2}{9} + \frac{2}{9} = \square$ $\qquad$ $4 \times \frac{2}{9} = \square$

e)

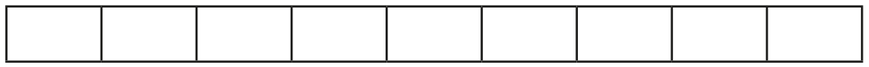

$\frac{4}{9} + \frac{4}{9} = \square$ $\qquad$ $2 \times \frac{4}{9} = \square$

What do you notice about parts c) and d)? Talk to a partner.

2 Complete the multiplications.

a) $2 \times \frac{3}{7} = \square$

b) $3 \times \frac{3}{11} = \square$

c) $\frac{2}{11} \times 4 = \square$

d) $5 \times \frac{2}{11} = \square$

e) $\frac{2}{15} \times 7 = \square$

f) $\frac{7}{15} \times 2 = \square$

3

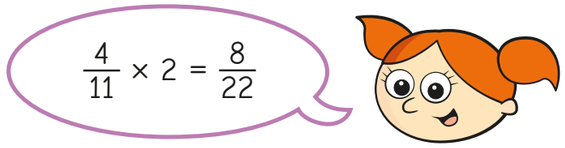

Explain the mistake that Alex has made.

_____

_____

_____

4

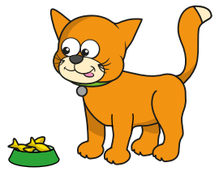

A cat eats $\frac{2}{15}$ of a bag of biscuits a day.

What fraction of the bag does the cat eat in 4 days?

$\square$

© White Rose Education 2022

5 Complete the multiplications.

Use the number lines to help you.

Give each answer as an improper fraction and as a mixed number.

a)

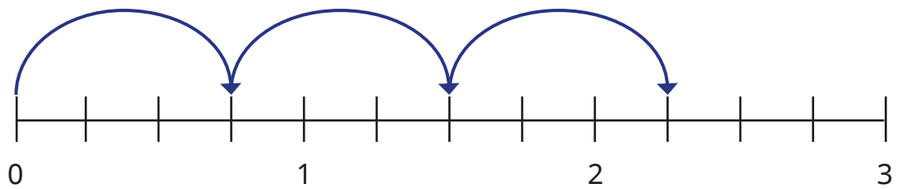

$3 \times \frac{3}{4} = \square = \square$

b)

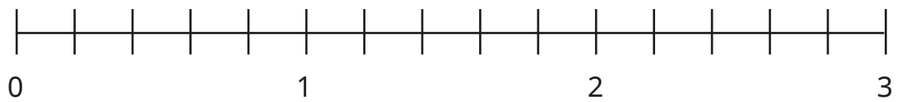

$4 \times \frac{3}{5} = \square = \square$

c)

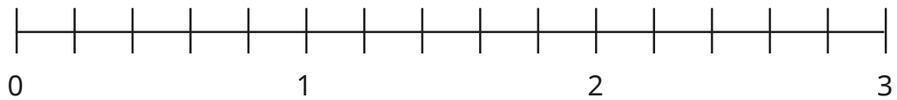

$3 \times \frac{4}{5} = \square = \square$

6 Complete the multiplications.

Give each answer as an improper fraction and as a mixed number.

a) $5 \times \frac{2}{3} = \square = \square$

b) $4 \times \frac{4}{5} = \square = \square$

c) $\frac{2}{7} \times 11 = \square = \square$

d) $4 \times \frac{7}{9} = \square = \square$

e) $17 \times \frac{2}{11} = \square = \square$

Describe the pattern you can see in the answers.

What could the next multiplication in the pattern be?

Write two possible options.

_____

_____

7 Here are some digit cards.

1	3	5	7

Use the digit cards to complete the multiplication.

$$\square \times \frac{\square}{8} = \frac{15}{8} = \square\frac{\square}{8}$$

© White Rose Education 2022